Trage die Namen der geometrischen Körper ein.

Welche Begrenzungsflächen erkennst du? Kreuze an. Schreibe die Anzahl dazu.

	□	▭	△	○
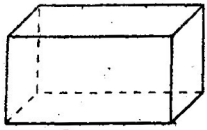 Name: Quader	2	4		
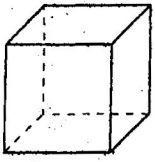 Name: Würfel	6			
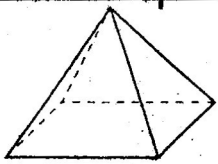 Name: Pyramide	1			
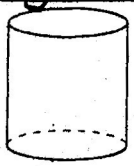 Name: Zylinder		1		2
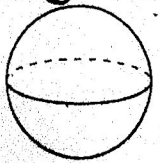 Name: Kugel				1